Name: .....

Count on from 10

How many? Write the total in the box.

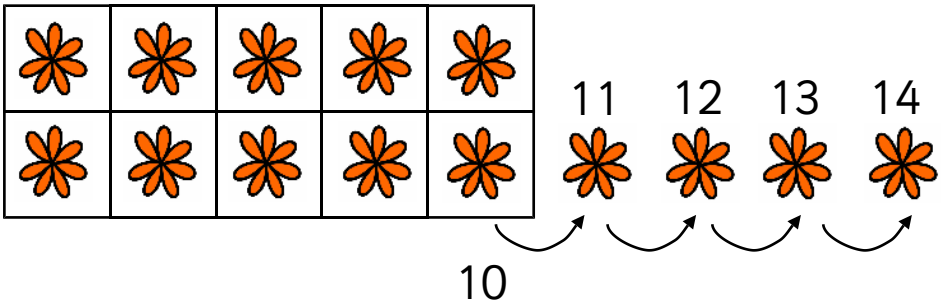

14

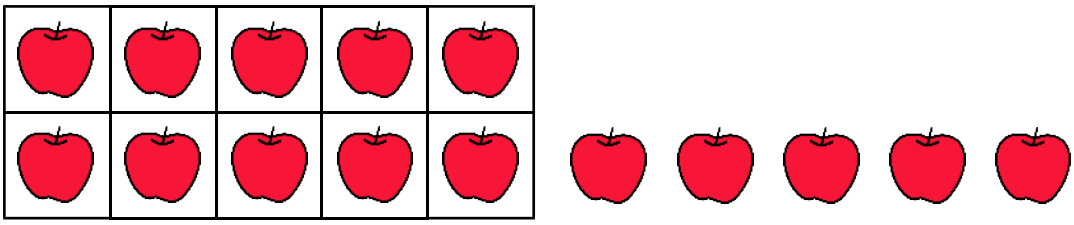

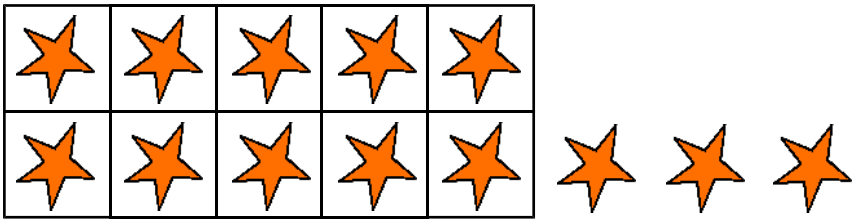

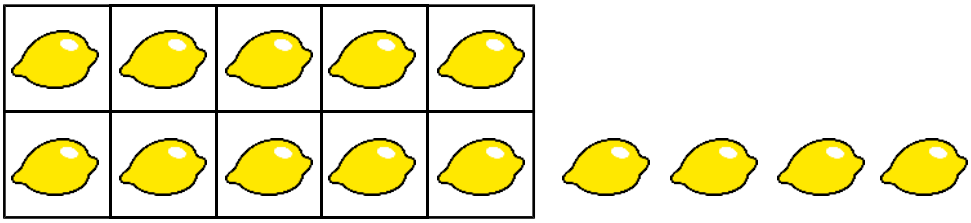

© www.ActivityVillage.co.uk - Keeping Kids Busy

Name: .....

Count on from 10

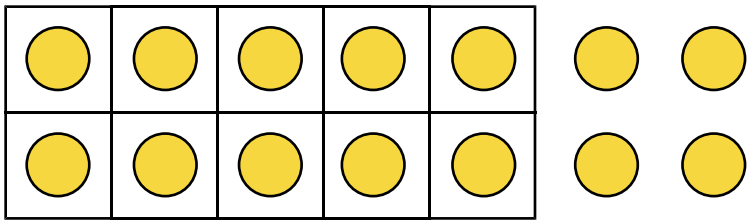

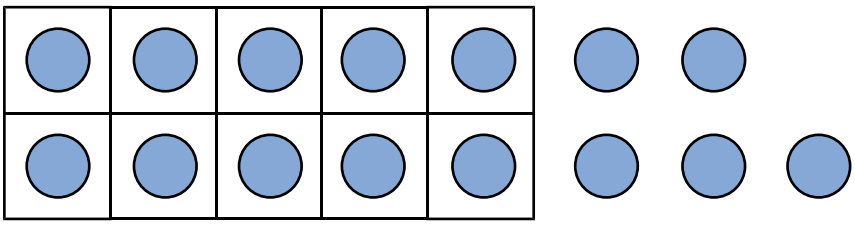

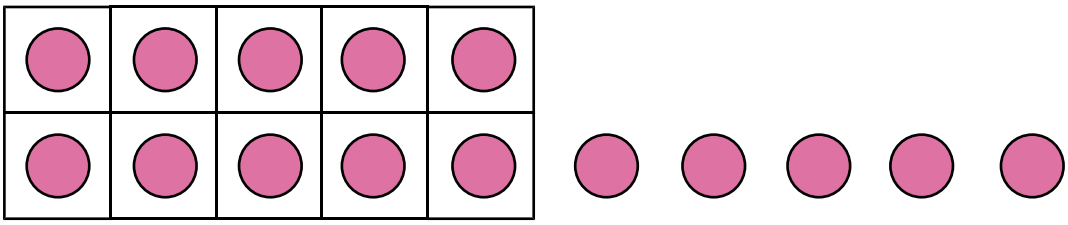

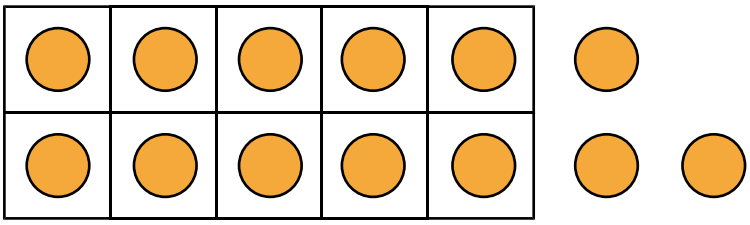

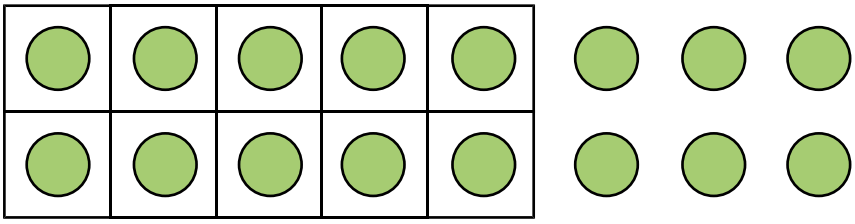

How many? Write the total in the box.

© www.ActivityVillage.co.uk - Keeping Kids Busy

Name: .....

Count on from 10

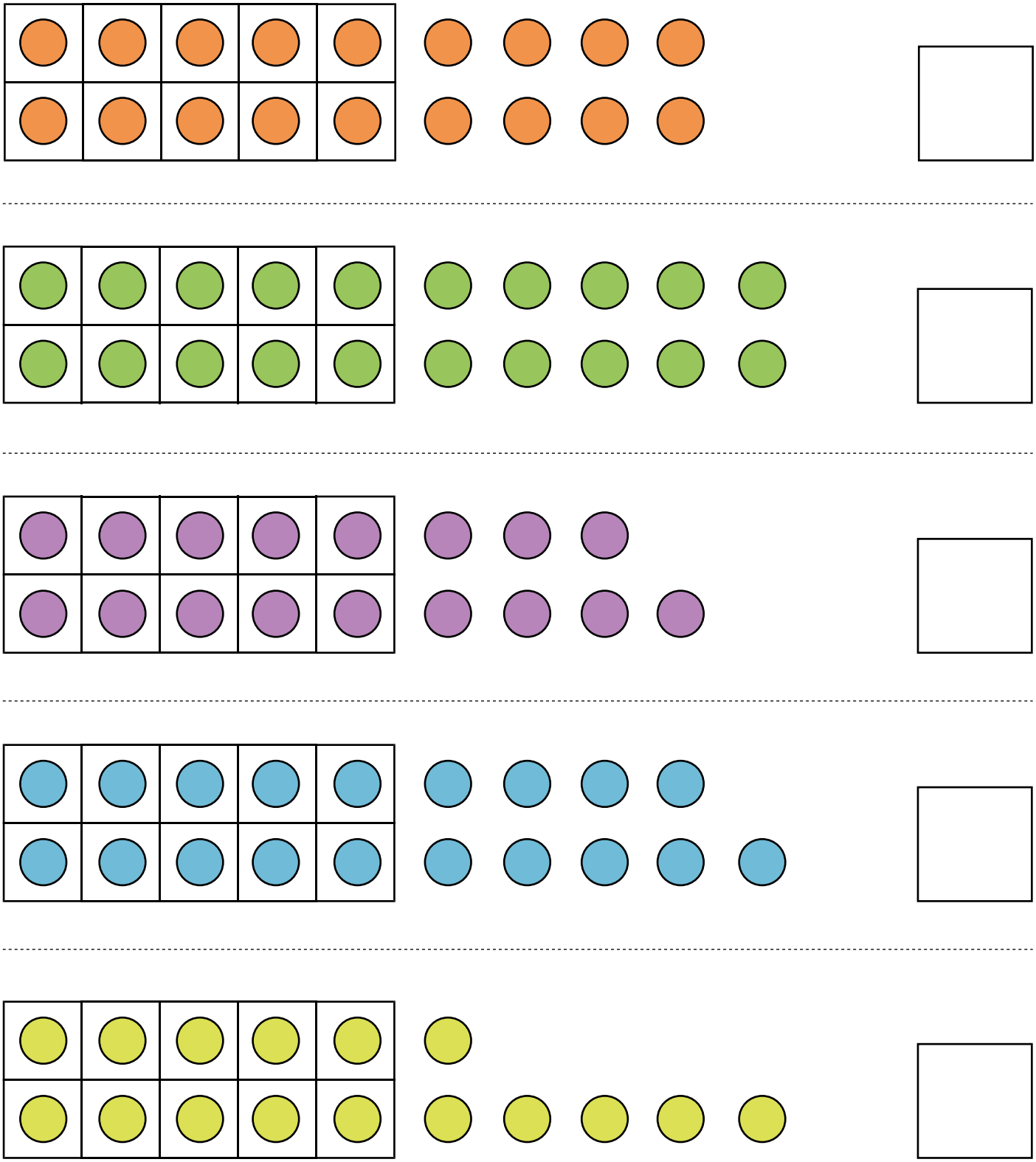

How many? Write the total in the box.

© www.ActivityVillage.co.uk - Keeping Kids Busy

Name: .....

Count on from 10

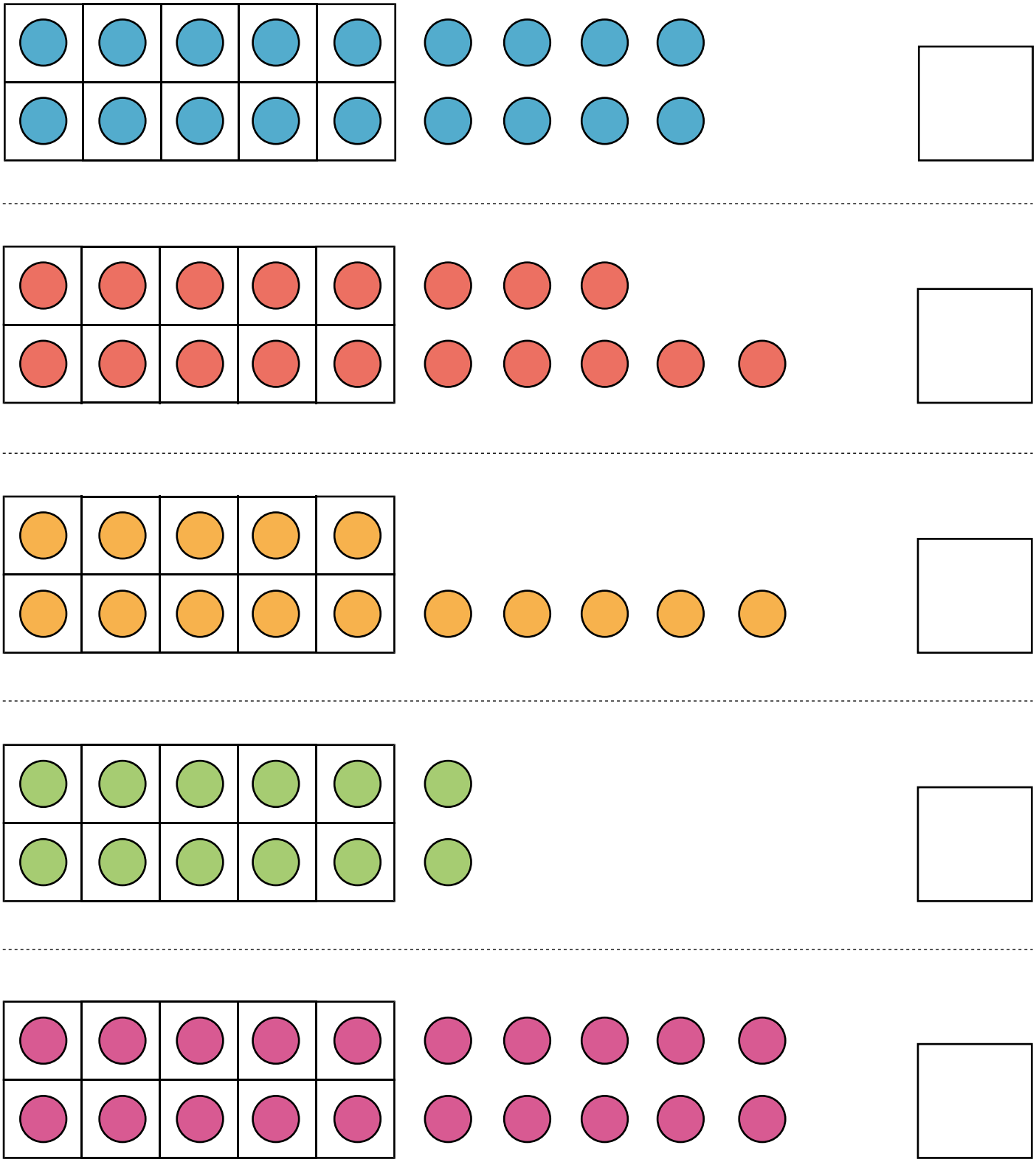

How many? Write the total in the box.

© www.ActivityVillage.co.uk - Keeping Kids Busy