Name: .....

More, Less or the Same?

Count and draw a circle around the group with more.

1. 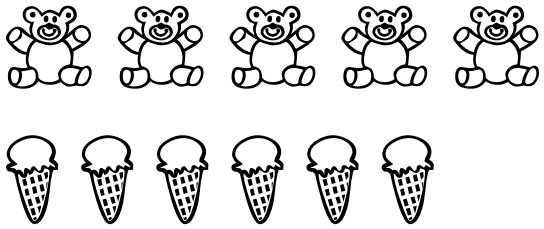

2. 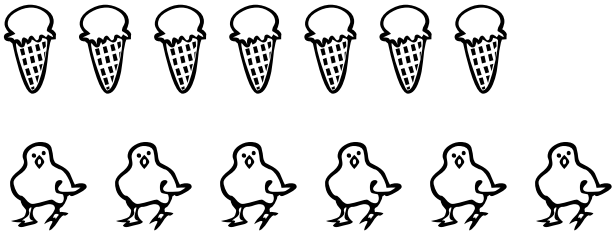

3. 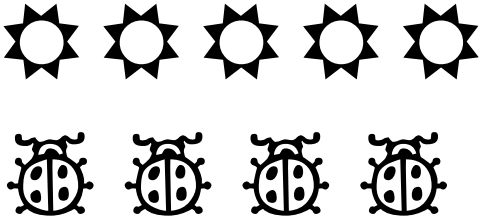

4. 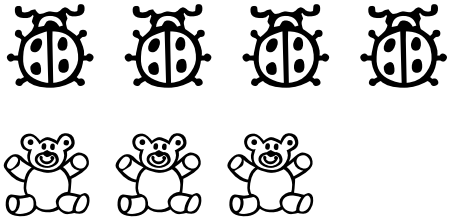

Colour 6 teddies.

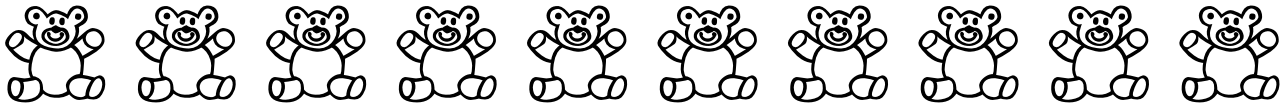

Colour the same number of bugs.

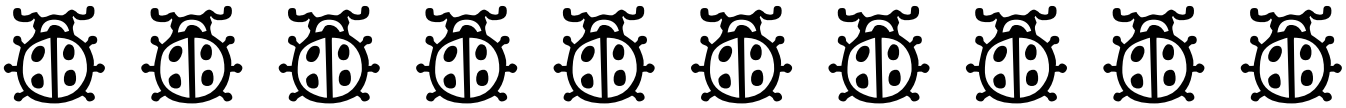

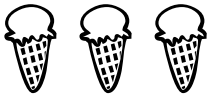

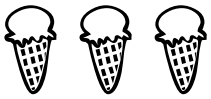

Which statement is correct?

is more than
is less than
is the same as

© www.ActivityVillage.co.uk - Keeping Kids Busy

Name: .....

More, Less or the Same?

Count and draw a circle around the group with more.

1. 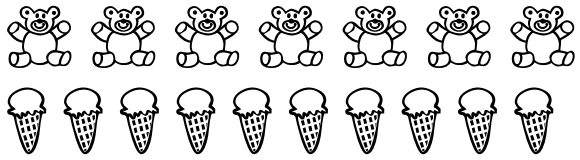

2. 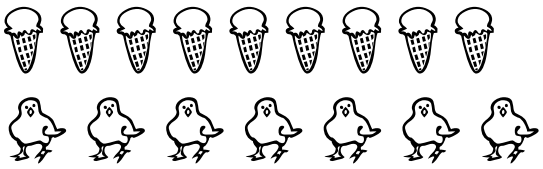

3. 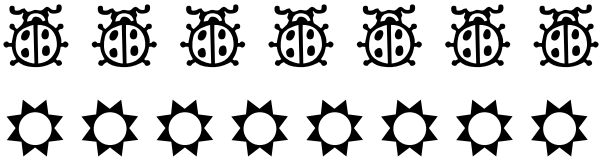

4. 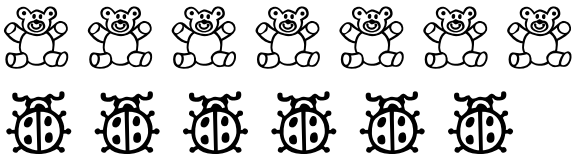

Colour 8 teddies red.

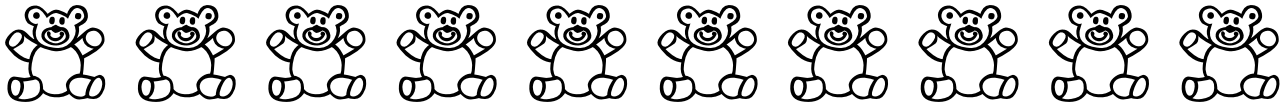

Now colour 7 teddies red and one more teddy blue.

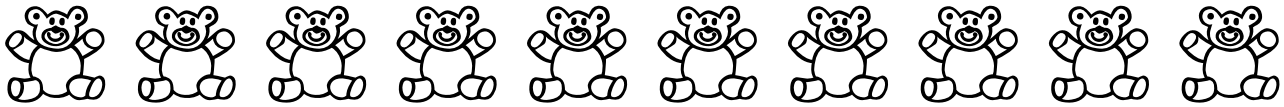

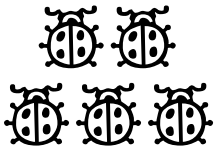

Which statement is correct?

is more than
is less than
is the same as

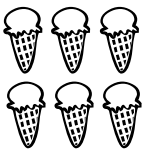

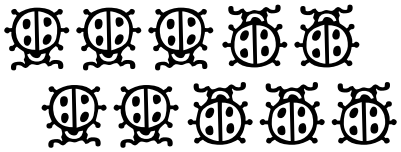

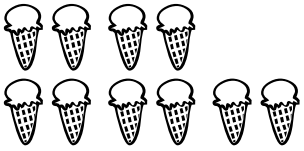

is more than
is less than
is the same as

© www.ActivityVillage.co.uk - Keeping Kids Busy